Name _____

Practice counting to 10. Circle the number of items in each box.

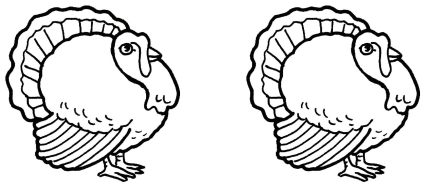

1 2 3

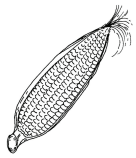

1 2 3

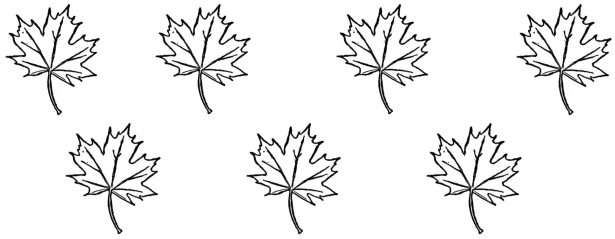

6 7 8

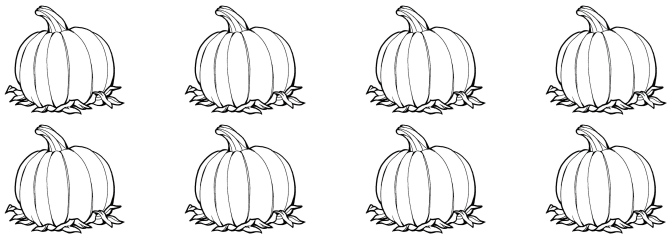

6 7 8

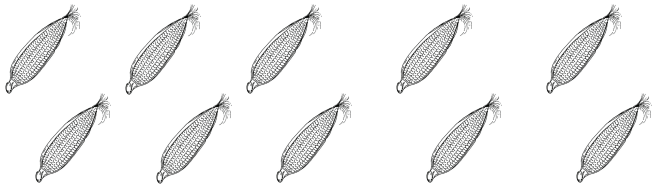

8 9 10

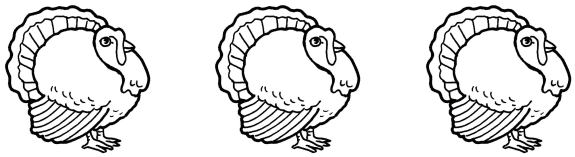

3 4 5

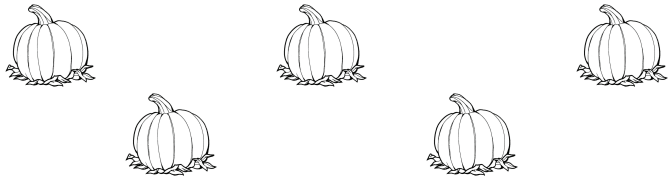

4 5 6

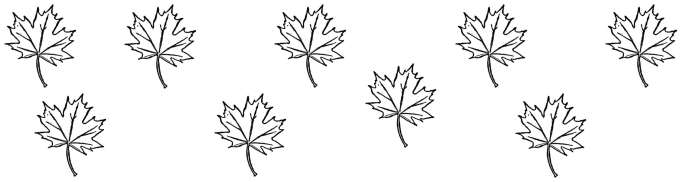

8 9 10

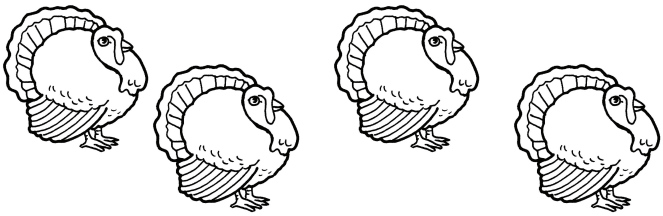

4 5 6

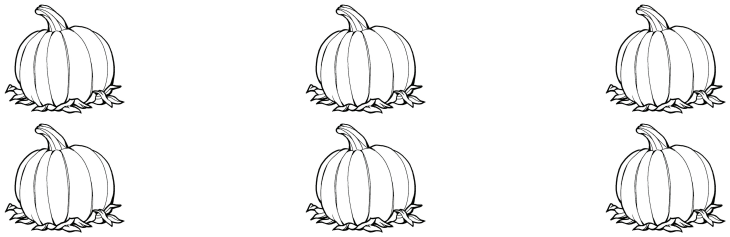

5 6 7